Name : _____ Score : _____

# Weight - More/Less

Choose the correct choice that describes the weight of each object.

1)

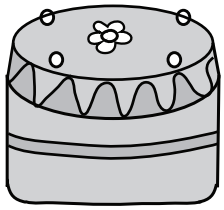

☐ More than 100 g ☐ Less than 100 g

2)

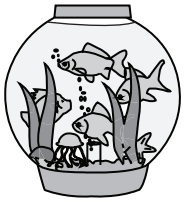

☐ More than 250 g ☐ Less than 250 g

3)

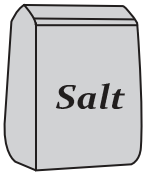


☐ More than 10 kg ☐ Less than 10 kg

4)

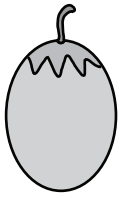

☐ More than 3 g ☐ Less than 3 g

5)

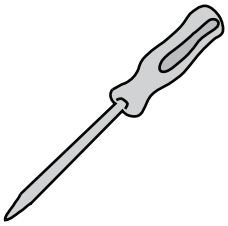

☐ More than 500 g ☐ Less than 500 g

6)

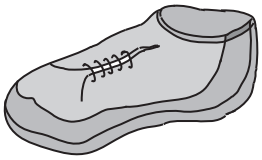

☐ More than 2 kg ☐ Less than 2 kg

7)

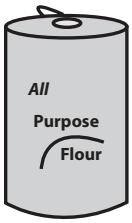


☐ More than 150 g ☐ Less than 150 g

8)

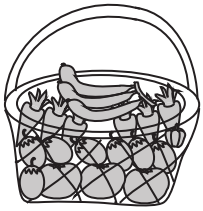

☐ More than 20 kg ☐ Less than 20 kg

9)

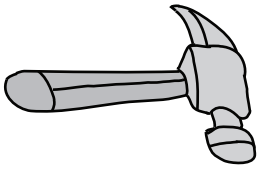

☐ More than 25 g ☐ Less than 25 g

10)

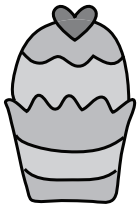

☐ More than 750 g ☐ Less than 750 g

Name : _____ Score : _____

**Answer Key**

Choose the correct choice that describes the weight of each object.

1)

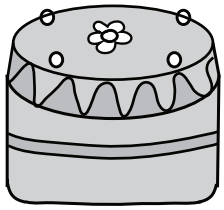

☑ More than 100 g ☐ Less than 100 g

2)

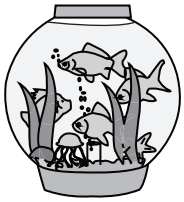

☑ More than 250 g ☐ Less than 250 g

3)

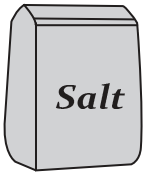


☐ More than 10 kg ☑ Less than 10 kg

4)

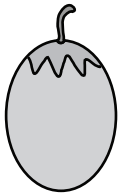

☑ More than 3 g ☐ Less than 3 g

5)

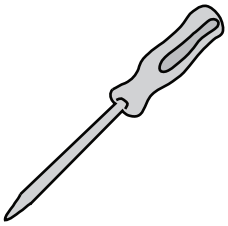

☐ More than 500 g ☑ Less than 500 g

6)

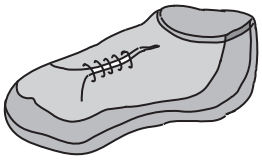

☐ More than 2 kg ☑ Less than 2 kg

7)

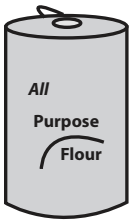


☑ More than 150 g ☐ Less than 150 g

8)

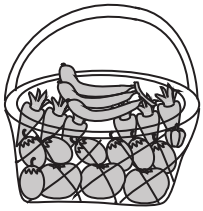

☐ More than 20 kg ☑ Less than 20 kg

9)

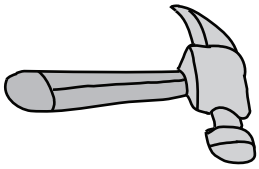

☑ More than 25 g ☐ Less than 25 g

10)

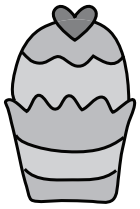

☐ More than 750 g ☑ Less than 750 g