Name : _____ Score : _____

Weight - More/Less

Choose the correct choice that describes the weight of each object.

1)

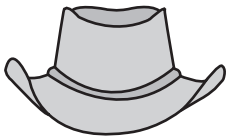

☐ More than 3 kg ☐ Less than 3 kg

2)

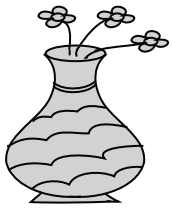

☐ More than 20 g ☐ Less than 20 g

3)

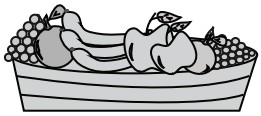

☐ More than 1 kg ☐ Less than 1 kg

4)

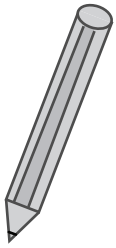

☐ More than 150 g ☐ Less than 150 g

5)

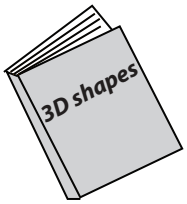

☐ More than 30 g ☐ Less than 30 g

6)

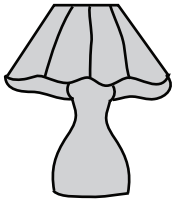

☐ More than 50 g ☐ Less than 50 g

7)

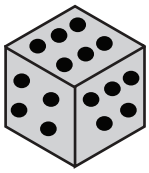

☐ More than 200 g ☐ Less than 200 g

8)

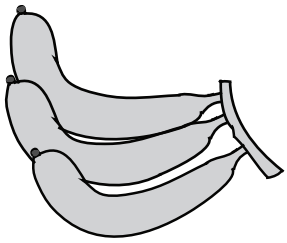

☐ More than 5 kg ☐ Less than 5 kg

9)

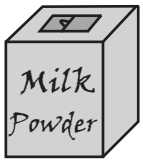

☐ More than 25 g ☐ Less than 25 g

10)

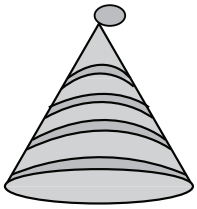

☐ More than 2 kg ☐ Less than 2 kg

Name : _____ Score : _____

Answer Key

Choose the correct choice that describes the weight of each object.

1)

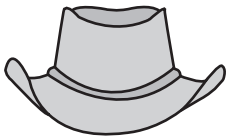

☐ More than 3 kg ☑ Less than 3 kg

2)

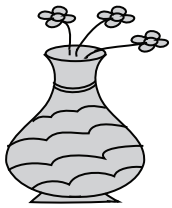

☑ More than 20 g ☐ Less than 20 g

3)

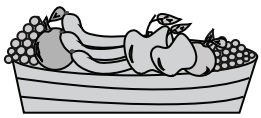

☑ More than 1 kg ☐ Less than 1 kg

4)

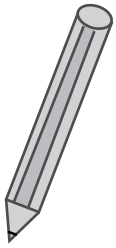

☐ More than 150 g ☑ Less than 150 g

5)

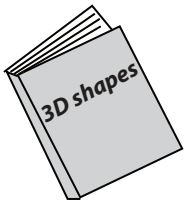

☑ More than 30 g ☐ Less than 30 g

6)

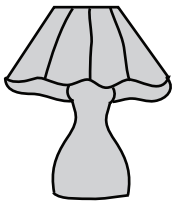

☑ More than 50 g ☐ Less than 50 g

7)

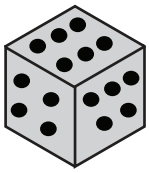

☐ More than 200 g ☑ Less than 200 g

8)

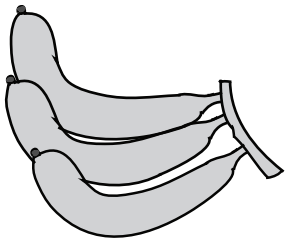

☐ More than 5 kg ☑ Less than 5 kg

9)

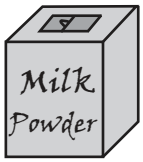

☑ More than 25 g ☐ Less than 25 g

10)

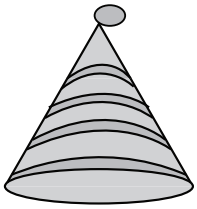

☐ More than 2 kg ☑ Less than 2 kg